Tangram Polygon Challenge

Try making the polygons using different numbers of tangram pieces. Draw your findings on the chart below. Some solutions may not be possible.

# of Pieces ➔	1	2	3	4	5	6	7
Square							
Triangle							
Trapezoid							
Parallelogram							
Pentagon							

Developed by Laura Candler (Teaching Resources at http://home.att.net/~teaching)